Translations Lesson 7: Self-Assessment

Student Activity

Name _____

Class _____

In this lesson, you will be given the opportunity to summarize, review, explore and extend ideas about Translations.

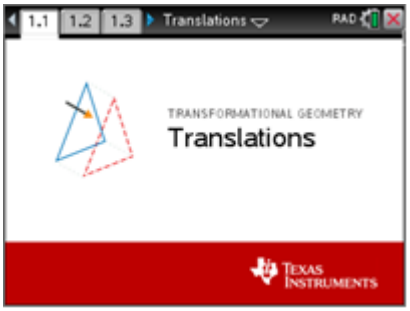

<u>It is important that one of the Translations Tours be done before any Translations lessons.</u>

1 – 4. Make a sketch of each on the grid supplied.

1.

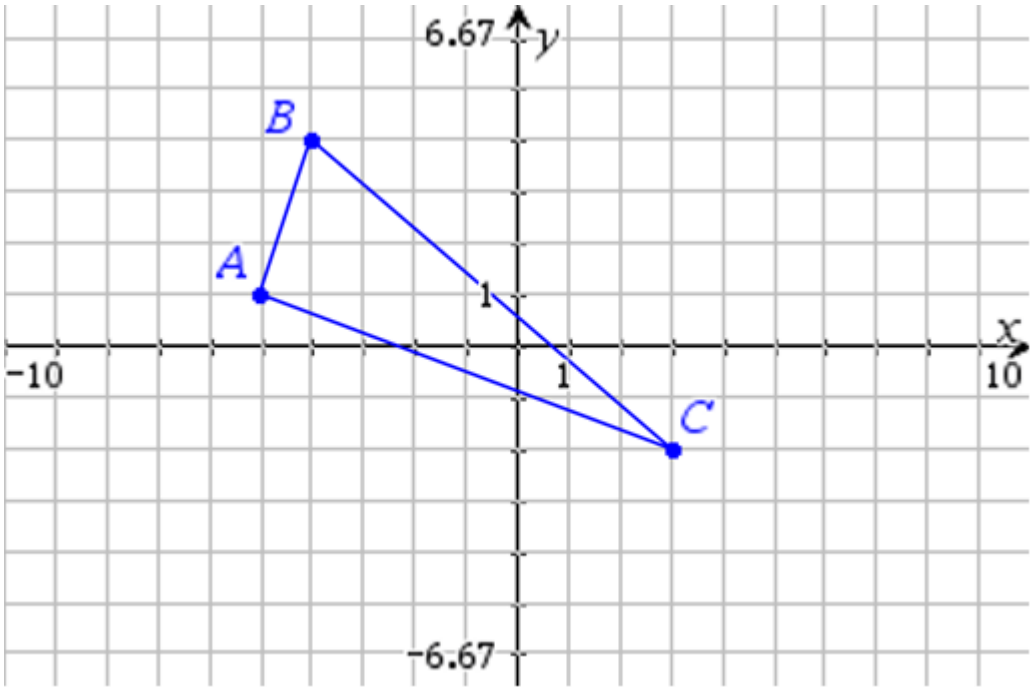

Translate ΔABC down 4 units. Then fill in the blanks with appropriate responses.

a. If $m\angle C = 35^o$, then $m\angle$_____ = _____^{o}

b. If BC = 8 cm, then _____ = _____ cm.

c. If the slope of $\overline{BC} = -\frac{6}{7}$, then the slope of _____ = _____.

d. If the perimeter of ΔABC = 17 in, then the perimeter of _____ = _____

e. If the coordinates of a point G on ΔABC are (x, y), then the coordinates of G' are _____

©2017 Texas Instruments Incorporated

2.

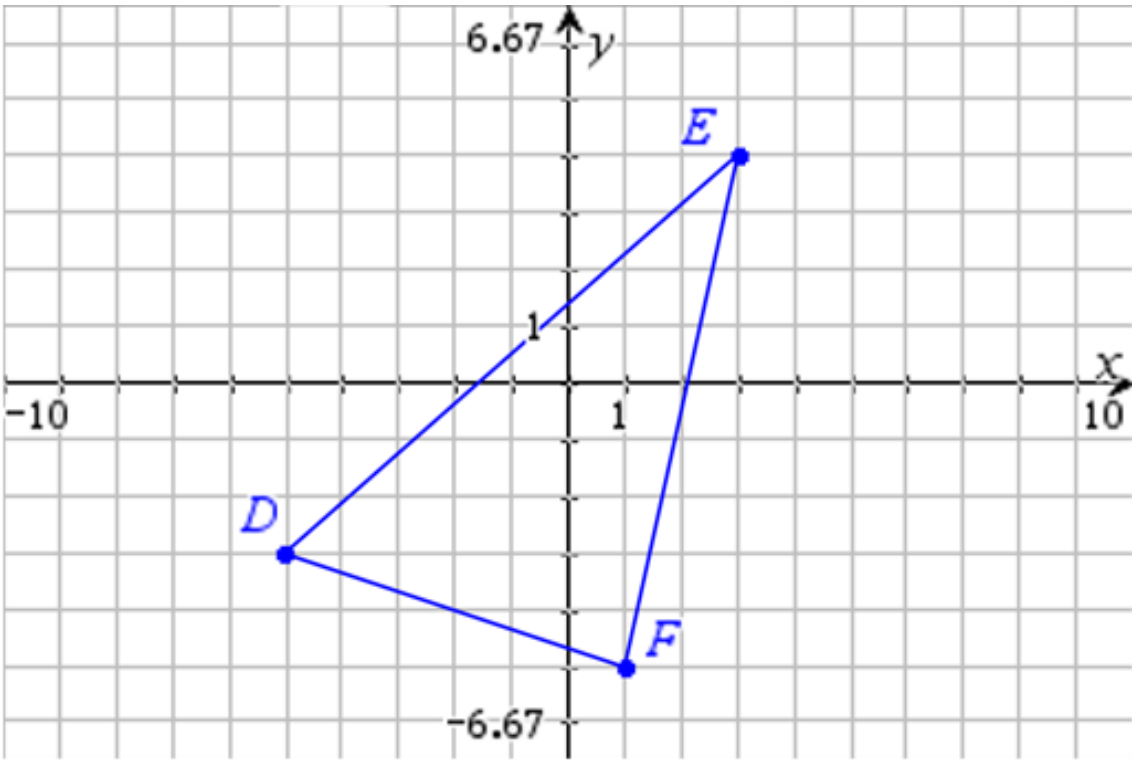

Translate ΔDEF 5 units to the right. Then fill in the blanks with appropriate responses.

a. If $m\angle F = 70^o$, then $m\angle$_____ = _____^{o}

b. if the slope of $\overline{DE} = \frac{7}{8}$, then the slope of _____ = _____

c. If the coordinates of E are (3, 4), then the coordinates of _____ are _____

d. If the area of ΔDEF is 24 sq cm, then the area of _____ is _____

e. If the coordinates of a point H on ΔDEF are (x, y), then the coordinates of H' are _____

f. Name two segments that are parallel to $\overline{DD'}$ and state their slopes.

_____

3.

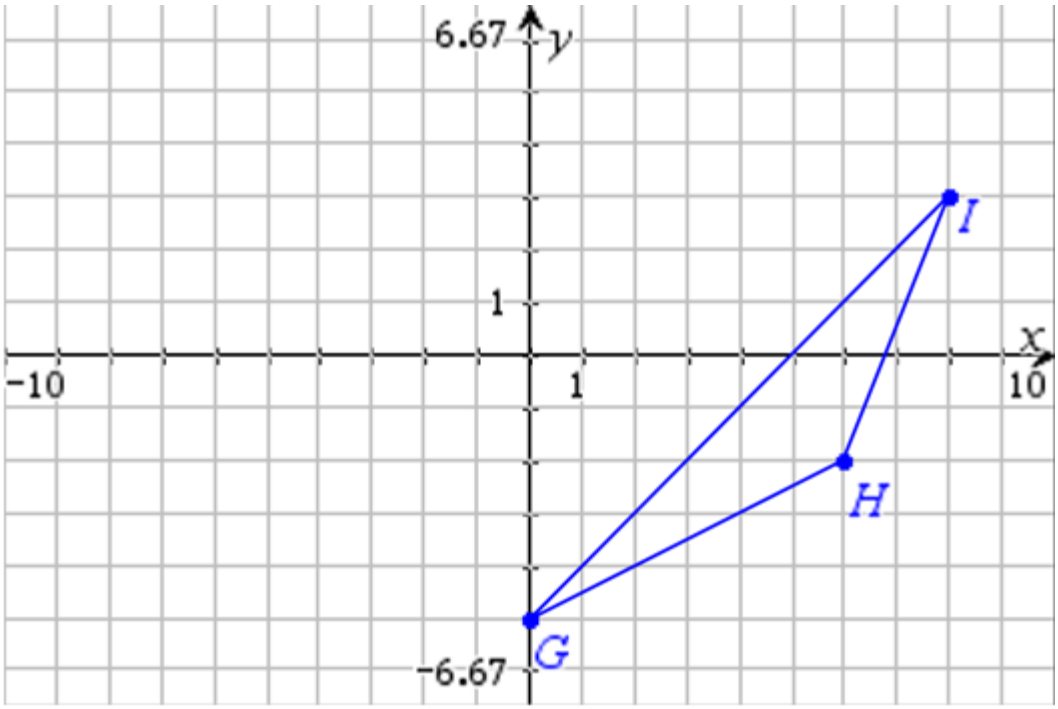

Translate ΔGHI up 3 units and to the left 6 units. Then fill in the blanks with appropriate responses.

a. If GH = 9 in, then _____ = _____ in

b. If the perimeter of ΔGHI is 36 cm, then the perimeter of _____ is _____.

c. If the slope of $\overline{HI} = \frac{5}{2}$, then the slope of _____ = _____

d. If the coordinates of H are (6, – 2), then the coordinates of _____ are _____

e. If the coordinates of a point P on ΔGHI are (x, y), then the coordinates of P' are _____

f. Name three sets of parallel segments and list the slope of each:

_____ slope is _____

_____ slope is _____

_____ slope is _____

©2017 Texas Instruments Incorporated

4.

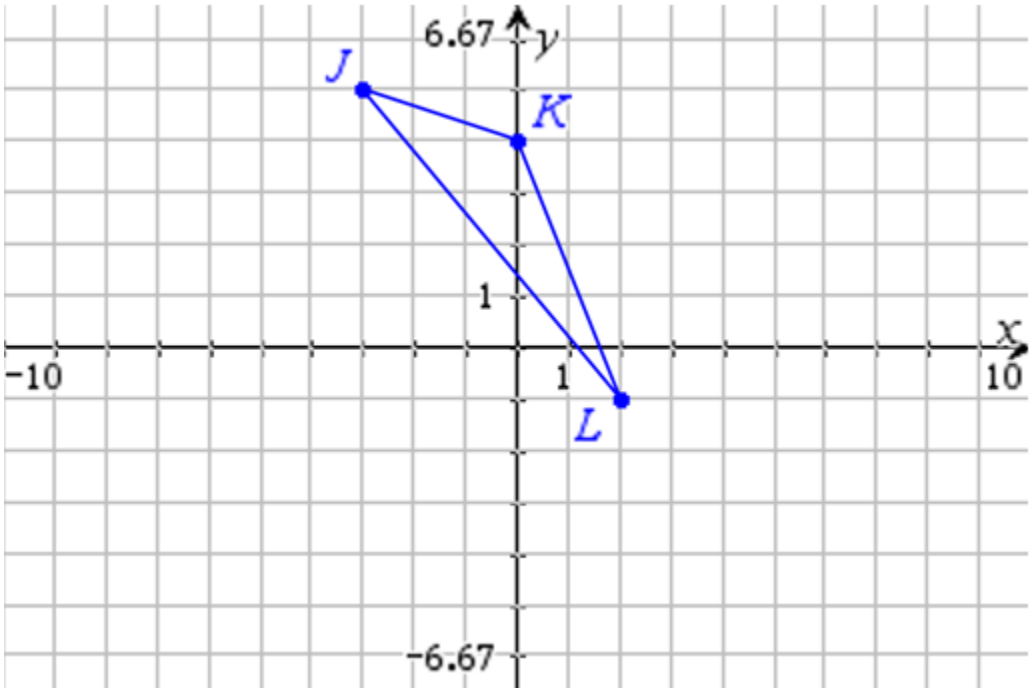

Translate ΔJKL to the right 4 units and down 2 units. Then fill in the blanks with appropriate responses.

a. If $m\angle K = 125^o$, then the $m\angle$ _____ = _____ ^{o}

b. If JL = 24 in, then _____ = _____ in

c. If the area of $\Delta JKL = 40\,sq\,in$, then the area of _____ = _____

d. If the slope of $\overline{JK} = -\frac{1}{3}$, then the slope of _____ = _____

e. If the coordinates of L are (2, – 1), then the coordinates of _____ are _____

f. If the coordinates of a point Q on ΔJKL are (x, y), then the coordinates of Q' are _____

g. Name three sets of parallel segments and list the slope of each:

_____ slope is _____

_____ slope is _____

_____ slope is _____

5 – 8. Make a sketch of each in the space provided.

5.

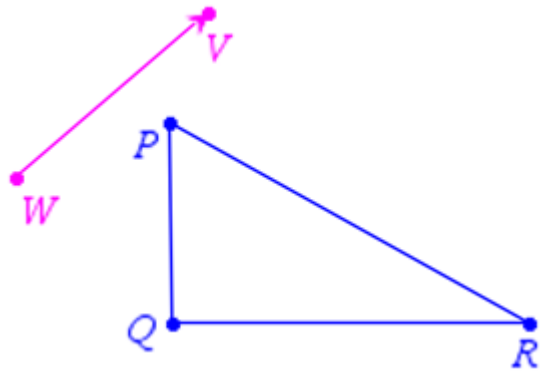

Translate ΔPQR about $\overrightarrow{WV}$. Use a straightedge.

6.

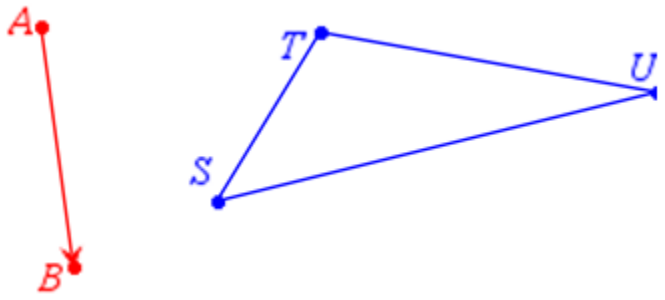

Translate ΔSTU about $\overrightarrow{AB}$. Use a straightedge.

7.

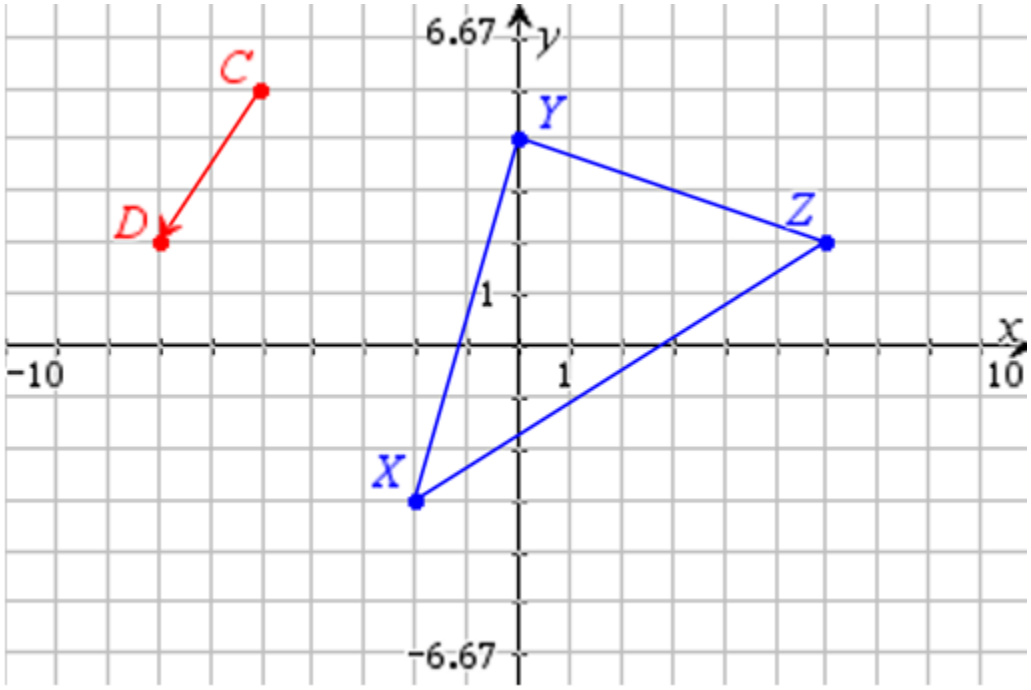

Translate ΔXYZ by vector $\overrightarrow{CD}$. Use a straightedge.

a. What segments are parallel to vector $\overrightarrow{CD}$? _____

What is the slope of each of those segments? _____

b. Name three other pairs of segments that are also parallel and state their slopes:

_____ slope is _____

_____ slope is _____

_____ slope is _____

8.

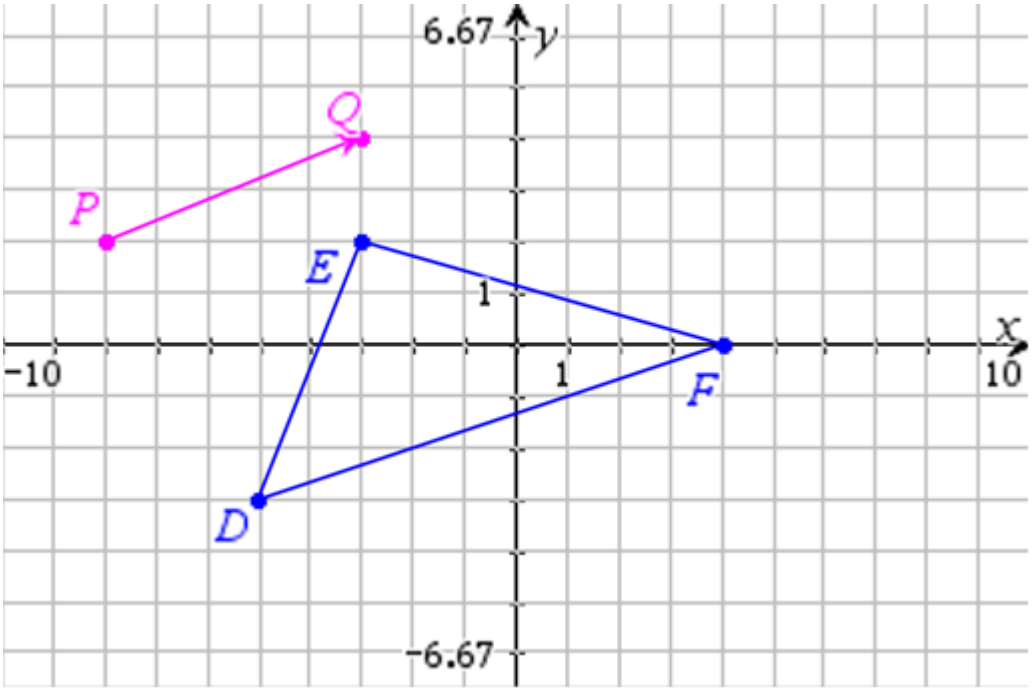

Translate ΔDEF by vector $\overrightarrow{PQ}$.

a. What segments are parallel to vector $\overrightarrow{PQ}$? _____

What is the slope of each of those segments? _____

b. Name three other pairs of segments that are also parallel and state their slopes:

_____ slope is _____

_____ slope is _____

_____ slope is _____

9. Given: ΔDEF is translated to the left 7 units and up 5 units.

a. If D has coordinates (5, 7), what are the coordinates for D'? _____

b. If E has coordinate (– 3, – 7), what are the coordinates of E'? _____

c. If F' has coordinates (1, 6), what are the coordinates of F? _____

d. If D has coordinates (x, y), what are the coordinates for D'? _____

e. If E' has coordinates (p, q), what are the coordinates for E? _____

10. Given: ΔPQR is translated to the right 8 units and down 3 units.

a. If P has coordinates (5, 7), what are the coordinates for P'? _____

b. If Q has coordinate (– 3, – 7), what are the coordinates of Q'? _____

c. If R' has coordinates (1, 6), what are the coordinates of R? _____

d. If P has coordinates (x, y), what are the coordinates for P'? _____

e. If P' has coordinates (a, b), what are the coordinates for P? _____

11. Given: ΔXYZ is translated down 7 units and to the left 10 units.

a. If X has coordinates (5, 7), what are the coordinates for X'? _____

b. If Y has coordinate (– 3, – 7), what are the coordinates of Y'? _____

c. If Z' has coordinates (1, 6), what are the coordinates of Z? _____

d. If X has coordinates (a, b), what are the coordinates for X'? _____

e. If E' has coordinates (c, d), what are the coordinates for E? _____

©2017 Texas Instruments Incorporated