What is Standard Deviation?

Teachers Teaching with Technology™
Professional Development from Texas Instruments

Student Worksheet

7 8 **9** **10** **11** 12

TI-Nspire | Investigation | Student | 30 min

Introduction

Jamal and Rudi play for a local cricket club. Their first four lots of scores for the season are:

Jamal: 29, 35, 29 and 27

Rudi: 7, 12, 18, and 83

This exploration compares the scores for each cricketer and looks at the ways their scores are similar and the ways in which they are different. It also explores the usefulness of a new statistical measure, the *standard deviation*.

Part 1: Exploring deviation

Question 1.

Copy and complete the following to calculate the mean score for each boy.

a) Jamal's mean batting score = $\dfrac{\square+\square+\square+\square}{\square}=\dfrac{\square}{\square}=\square$

Rudi's mean batting score = $\dfrac{\square+\square+\square+\square}{\square}=\dfrac{\square}{\square}=\square$

b) What do the mean scores tell us about the boys' scores? What do the mean scores not tell us about the boys' scores?

The mean provides a measure of the centre of a statistical variable, but not information about how spread out the scores may be. To measure the 'spread' of the data, we will look at how much each individual score deviates (is different) from the mean score.

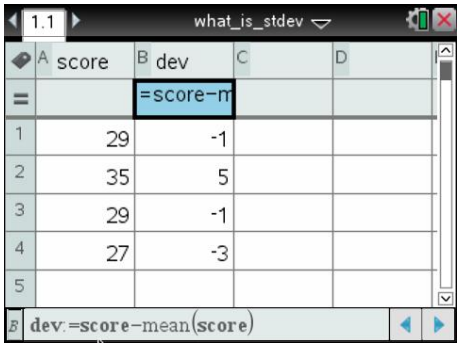

On the TI-Nspire CAS:

- Press HOME-1 to create a New Document, and then press the relevant icon to add a **Lists & Spreadsheet** page.
- Type **score** as the variable name for column A, then enter Jamal's scores into this column.
- Type **dev** as the variable name for column B, then in the cell below, type in the formula **=score-mean(score)**.

© Texas Instruments 2016. You may copy, communicate and modify this material for non-commercial educational purposes provided all acknowledgements associated with this material are maintained.

Author: D. Tynan

Now use your spreadsheet to answer the following questions.

Question 2.

a) Which score deviates the most from the mean score?

b) Which score is closest to the mean score?

Question 3.

a) A possible measure of the 'average' deviation is the 'mean' deviation, which is calculated as follows (copy and complete).

$$\text{Jamal's mean deviation} = \frac{\text{Sum of deviations}}{\text{Number of scores}}$$

$$= \frac{\square + \square + \square + \square}{\square} = \frac{\square}{\square} = \square$$

b) Is this a useful measure of the 'average' deviation? Why/why not?

Another possible way of measuring the 'average' deviation is to square each deviation first, find the mean of the squared deviations, and to find the square root of this.

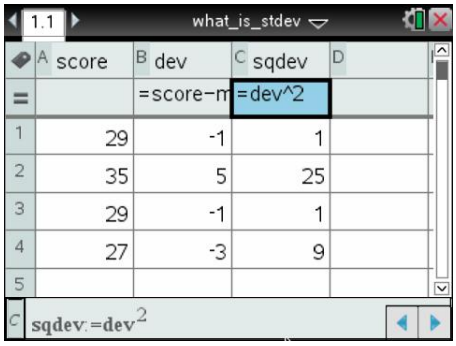

On the TI-Nspire CAS

- Type **sqdev** as the variable name for column C
- In the cell below, type in the formula **=dev²**.

Note that all squared deviations are positive.

The mean 'squared' deviation of Jamal's scores can be calculated in the following manner.

Question 4.

Copy and complete the following, giving your answer in simplest fraction form.

$$\text{Jamal's mean squared deviation} = \frac{\text{Sum of squared deviations}}{\text{Number of scores}}$$

$$= \frac{\square + \square + \square + \square}{\square} = \frac{\square}{\square} = \square$$

© Texas Instruments 2015. You may copy, communicate and modify this material for non-commercial educational purposes provided all acknowledgements associated with this material are maintained.

Author: D. Tynan

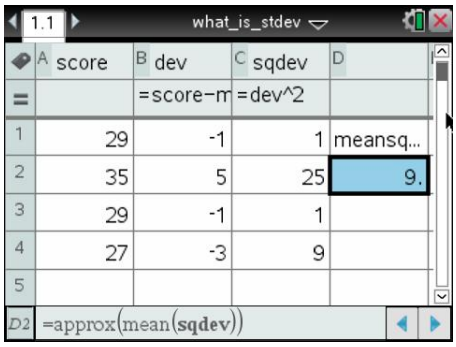

To calculate the mean 'squared' deviation of Jamal's scores, do the following. on the TI-Nspire CAS

- Move to cell D1, and type the label **meansqdev**.
- Move to cell D2, and type the formula **=approx(mean(sqdev))**.

Confirm that it gives the same answer for the mean 'squared' deviation as the one you found above.

Finally, to find the 'average' deviation by this method, find the square root of the value of the average squared deviation.

Now we have a standardised measure of the mean deviation (referred to as the standard deviation), which ignores whether the individual deviations are positive or negative.

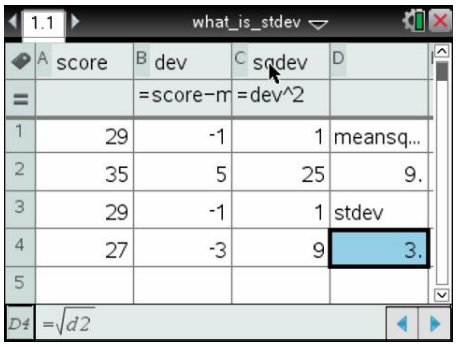

To calculate the standard deviation of Jamal's scores on the TI-Nspire CAS

- Move to cell D3, and type the label **stdev**.
- Move to cell D4, and type the formula **= sqrt(D2)**

Now lets look at the spread of Rudi's batting scores (7, 12, 18 and 83 runs).

On the spreadsheet, change the values in Column A to Rudi's scores.

Question 5.

For these new scores, find (correct to 2 decimal places)

a) the mean squared deviation

b) the standard deviation

Question 6.

Compare the standard deviation of Rudi's scores with the standard deviation of Jamal's scores found previously. What do you notice? What does this suggest?

© Texas Instruments 2015. You may copy, communicate and modify this material for non-commercial educational purposes provided all acknowledgements associated with this material are maintained.

Author: D. Tynan

Now, suppose Rudi is about to bat again for the fifth time. Try different scores for Rudi's fifth score.

Question 7.

a) What fifth innings score will make his standard deviation as low as possible?

b) What is the value of this standard deviation (correct to 2 decimal places)?

c) Explain why this score will achieve the smallest possible value for the standard deviation.

Part 2: Exploring the standard deviation

We now look at some other data to explore the idea of standard deviation, and how it is affected by the spread of the data values.

Using the TI-Nspire CAS spreadsheet template you have developed, answer the following questions.

Question 8.

a) Find 4 batting scores that have a mean score of 30 and a standard deviation of 0.

b) Find 4 batting scores that have a mean score of 30 and a standard deviation of 10.

c) Find 4 batting scores that have a mean score of 30 and a standard deviation of 20.

d) Explain the method you used to arrive at your answers above.

e) Find 4 batting scores (between 0 and 100 inclusive) that have the largest possible standard deviation.

f) Find 4 batting scores (between 0 and 100 inclusive) that have the smallest possible standard deviation.

g) Think about your answers to questions e and f. In your own words explain how the standard deviation is related to the spread of a data set.

© Texas Instruments 2015. You may copy, communicate and modify this material for non-commercial educational purposes provided all acknowledgements associated with this material are maintained.

Author: D. Tynan

Part 3: Changing the data

Consider the original 4 scores for Jamal. If each score had been 20 runs more, it is clear that his mean score (his 'batting average') would be higher, but by how much? Also, how would such an increase in each score affect the value of the standard deviation?

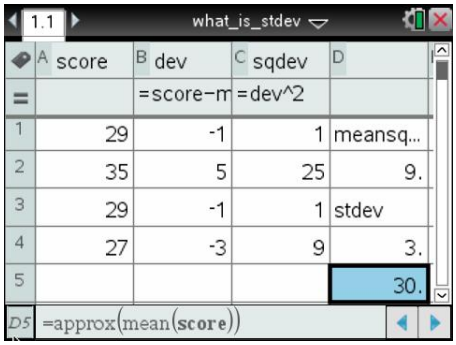

To do this with the aid of the spreadsheet template, we will add a formula in cell D5 that calculates the mean score.

- Move to cell D5.
- Type the formula **=approx(mean(score)**.

Now use your spreadsheet template to help answer these questions.

Question 9.

What effect does adding 20 runs to each score have upon

a) the mean score?

b) the standard deviation of the score?

c) Try repeating this by adding another 20 runs to each score.
What do you notice about the value in the mean and the standard deviation now?

d) Why do you think this happens?

Finally, we investigate what happens to the mean and standard deviation if we multiply each score by a given number (e.g. × 2 or doubling). What effect does this have on the mean and standard deviation?

Use your spreadsheet template to help answer the following questions.

Question 10.

What effect does doubling each of Jamal's original scores have upon the

a) the mean score?

b) the standard deviation of the score?

© Texas Instruments 2015. You may copy, communicate and modify this material for non-commercial educational purposes provided all acknowledgements associated with this material are maintained.

Author: D. Tynan

Experiment with some other values (e.g. tripling each score), and then copy and complete the following table.

	Original scores	**Original scores x 2**	**Original scores x 3**	**Original scores x 0.5**
Score 1	29			
Score 2	35			
Score 3	29			
Score 4	27			
Mean	30			
Standard deviation	3			

Question 11.

In your own words, summarise what happens to the values of the mean and standard deviation when each score is multiplied by a constant factor. Suggest a reason why this might happen.

Challenge

What would happen to the values of the mean and standard deviation if you were to double each score and then add 10? Try to do this by using the results from Part 3, and then check to see if you are correct. Generalise your result: if x represents the scores, then what will happen to the mean and standard deviation if each score is multiplied by a and then b is added (i.e. change x to $ax + b$)?

© Texas Instruments 2015. You may copy, communicate and modify this material for non-commercial educational purposes provided all acknowledgements associated with this material are maintained.

Author: D. Tynan